02.09.20

Bar models

Can you write an addition and subtraction for each bar using the given numbers ?

504	
265	239

_____

_____

743	
608	135

_____

_____

Can you complete the bar models below ?

589 + 307 = _____

678 - 546 = _____

908 - _____ = 321
